Day 2 Describing turns

- Make sure children are familiar with vocab- turn, half turn, full turn, clockwise and anti clockwise.
- Demo some turns and ask children what type of then and then children can have a go at making turns.

1

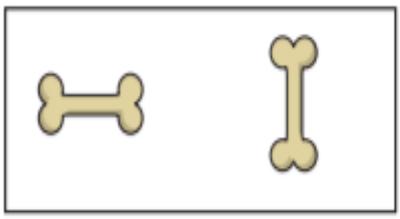

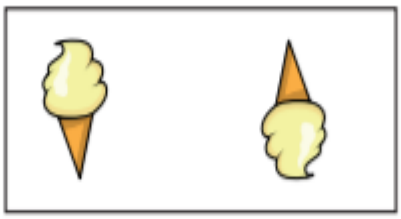

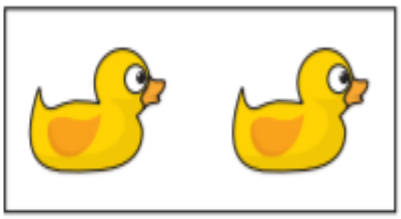

Match the picture to the turn.

full turn	half turn	quarter turn

2

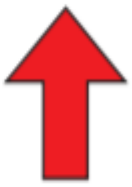

First, the arrow is pointing up.

Then, it turns half a turn.

a) Draw to show what the arrow looks like now.

b) Complete the sentence.

Now, the arrow is pointing _____.

3

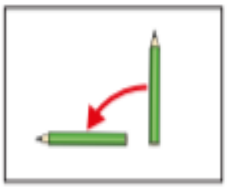

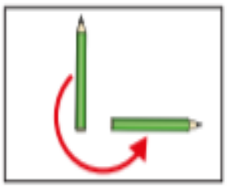

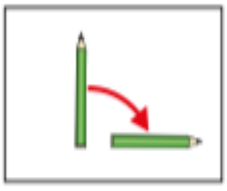

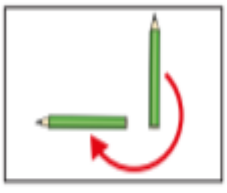

Match the picture to the turn.

quarter turn clockwise
quarter turn anticlockwise
three-quarter turn clockwise
three-quarter turn anticlockwise

4

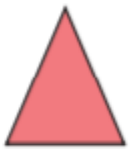

Draw to show what the triangle will look like after each turn.

a) A quarter turn clockwise.

b) A three-quarter turn anticlockwise.

What do you notice?

5 Choose words from the word bank to complete the sentence for each picture.

quarter	half	three-quarter
clockwise	anticlockwise	

The _____ has turned a

_____ turn _____.

a)

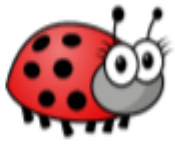

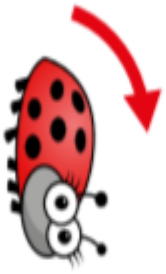

before **after**

b)

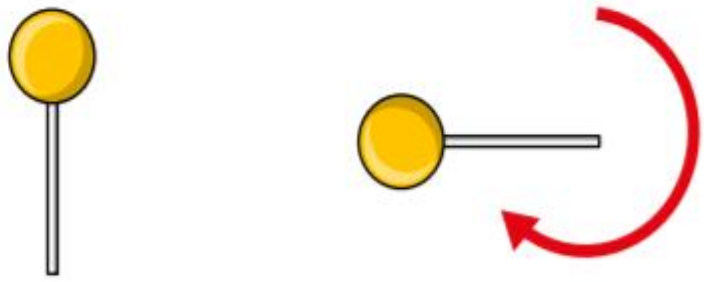

before after

c)

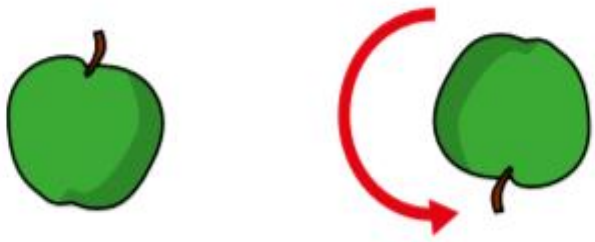

before after

6

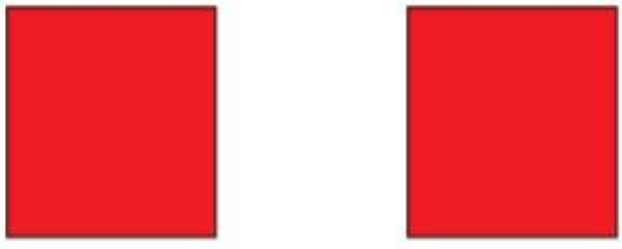

A square has been turned.

before after

Complete the sentence.

The square has turned a _____

turn _____.

Is there more than one answer?