Thursday 26th March 2020

LO: to compare mass

4a.

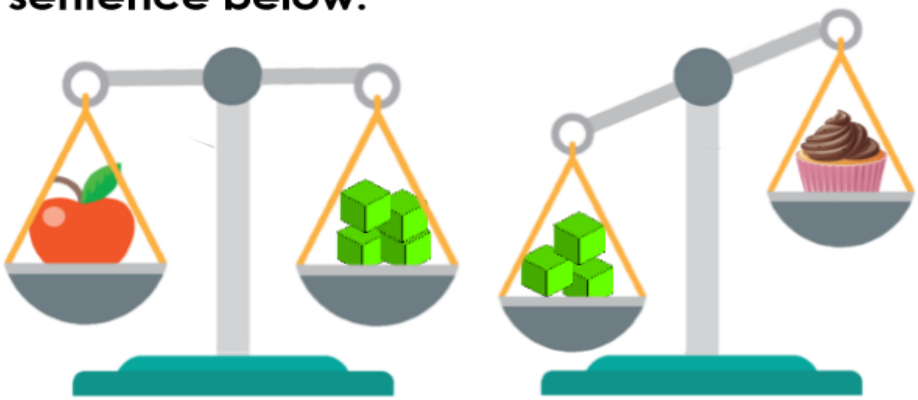

Choose the word to complete the sentence below.

The 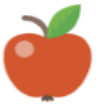 is _____ than the 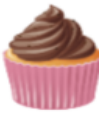

heavier | lighter

1 VF

5a.

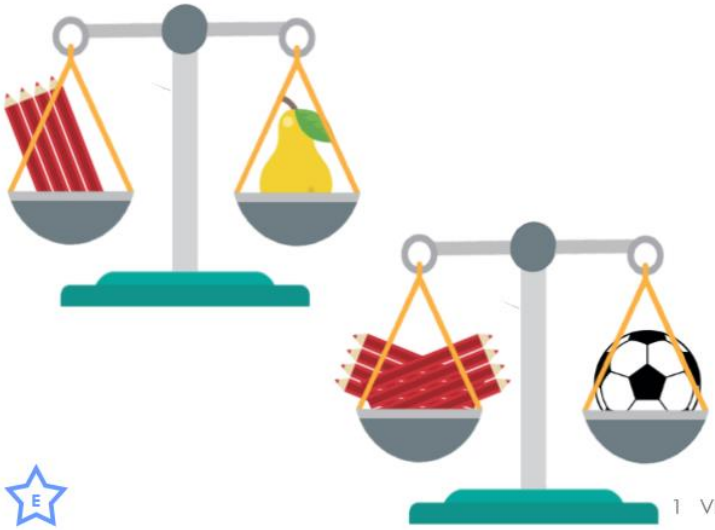

True or false? The pear is lighter than the ball.

1 VF

6a. Order the objects, lightest to heaviest.

A.

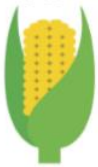

sweetcorn weigh

B.

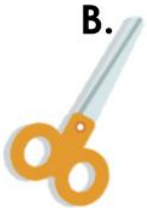

scissors weigh

C.

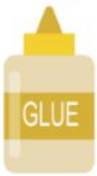

glue weighs

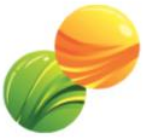

2 marbles heavier than glue

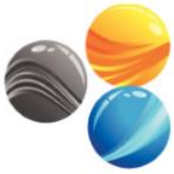

E

1 VF

4a.

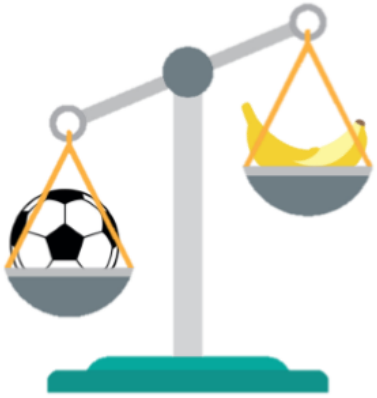

A ball weighs 15 marbles.
A banana weighs 5 marbles.

How many marbles lighter is the banana than the ball?

E

5

10

20

1 PS

8a.

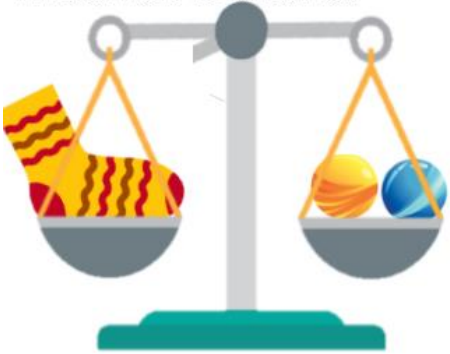

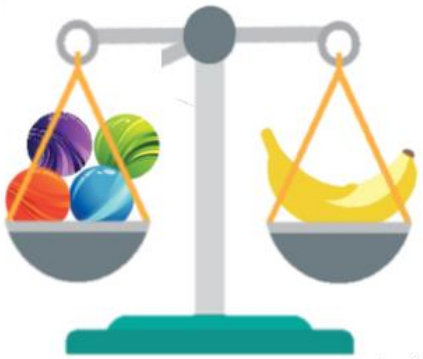

Jonah says the sock weighs half as much as banana.

Is he correct?
Explain your answer.

GD

1 R