Tuesday 24th March 2020

Yr 2 LO: To measure mass and weight

5a.

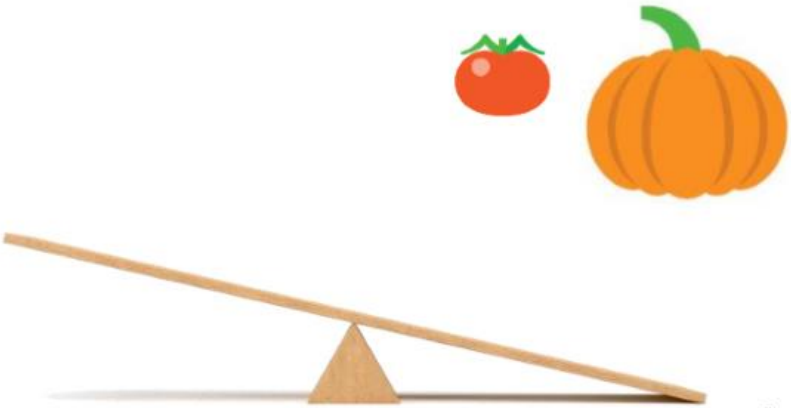

Draw lines to show which side of the balance the objects belong.

E

2
VF

6a. Use the words 'more' or 'less' to complete the sentence.

Shoes weigh _____ than socks.

E

2
VF

7a.

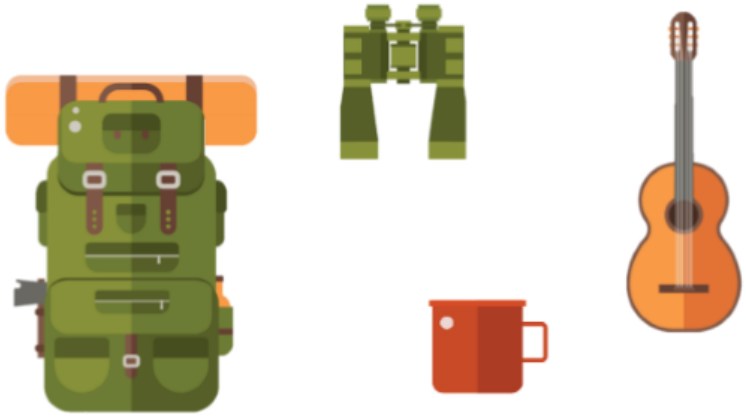

Order these objects from heaviest to lightest.

E

2
VF

8a.

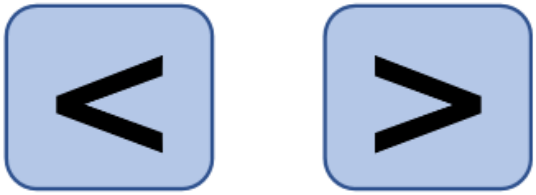

Which symbol could you swap for the underlined words?

A phone <u>is lighter than</u> a laptop.

Sunglasses <u>are heavier than</u> a hat.

E

2
VF

4a.

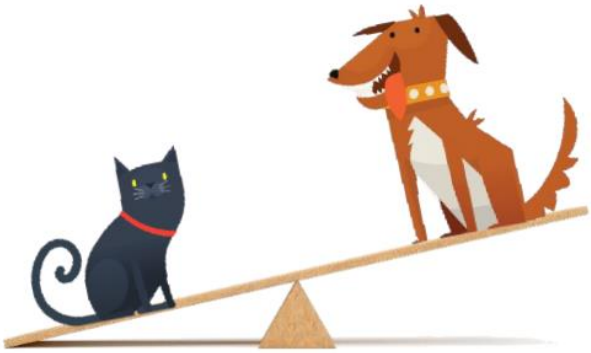

True or false?

Explain your answer.

E

2
P

8a.

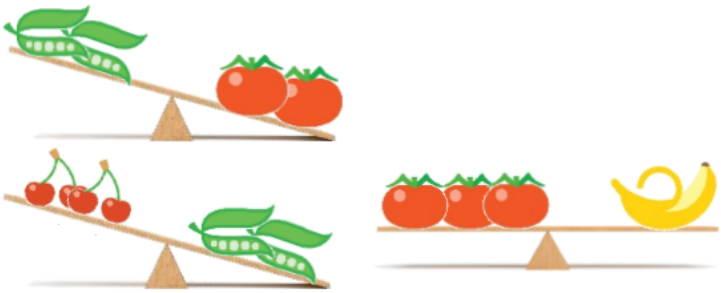

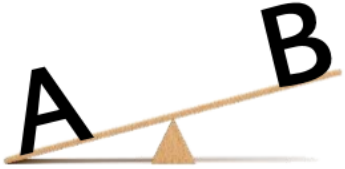

Look at the scales below.

Use one fruit from each scale above to make the scale below correct. Which fruit goes in place of each letter?

GD

2
PS.