2019 national curriculum tests

Key stage 1

Mathematics

Paper 2: reasoning

First name	
Middle name	
Last name	

Total marks	

Sourced from SATs-Papers.co.uk https://www.SATs-Papers.co.uk

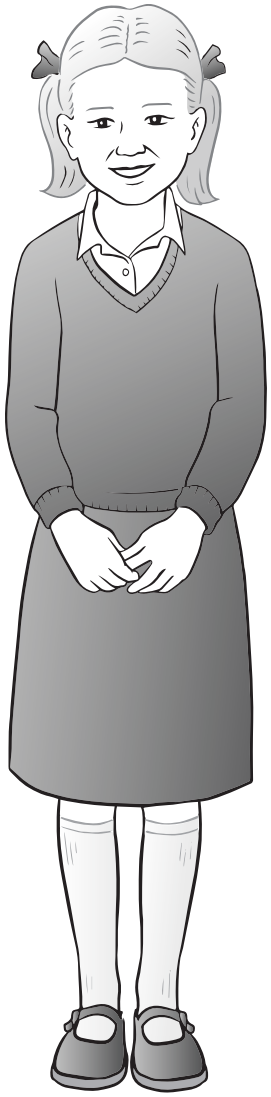

Amy

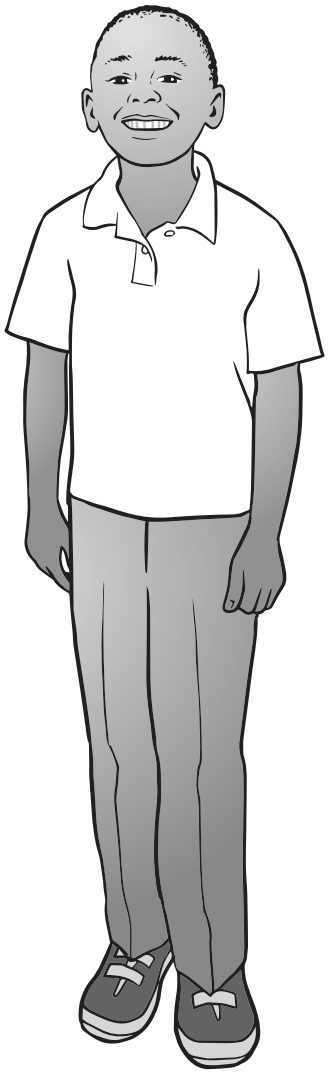

Ajay

Ben Sam Sita Kemi

Sourced from SATs-Papers.co.uk https://www.SATs-Papers.co.uk

Practice question

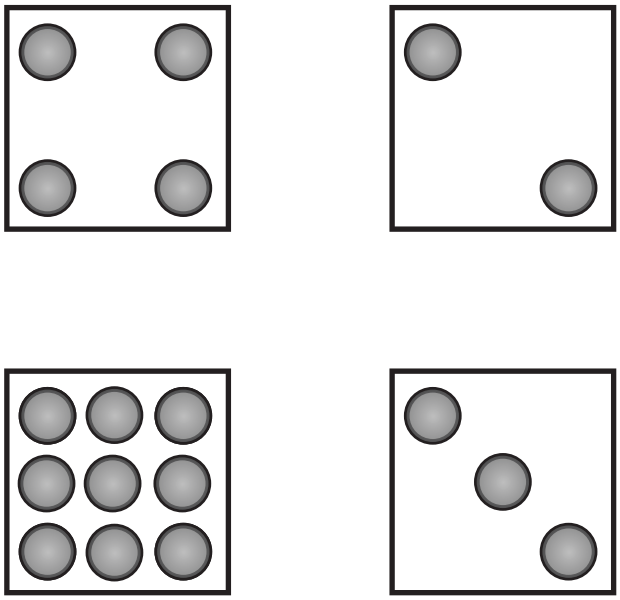

1

Monday

Friday

Wednesday

Saturday

1 mark

Sourced from SATs-Papers.co.uk https://www.SATs-Papers.co.uk

2

52 57

1 mark

3

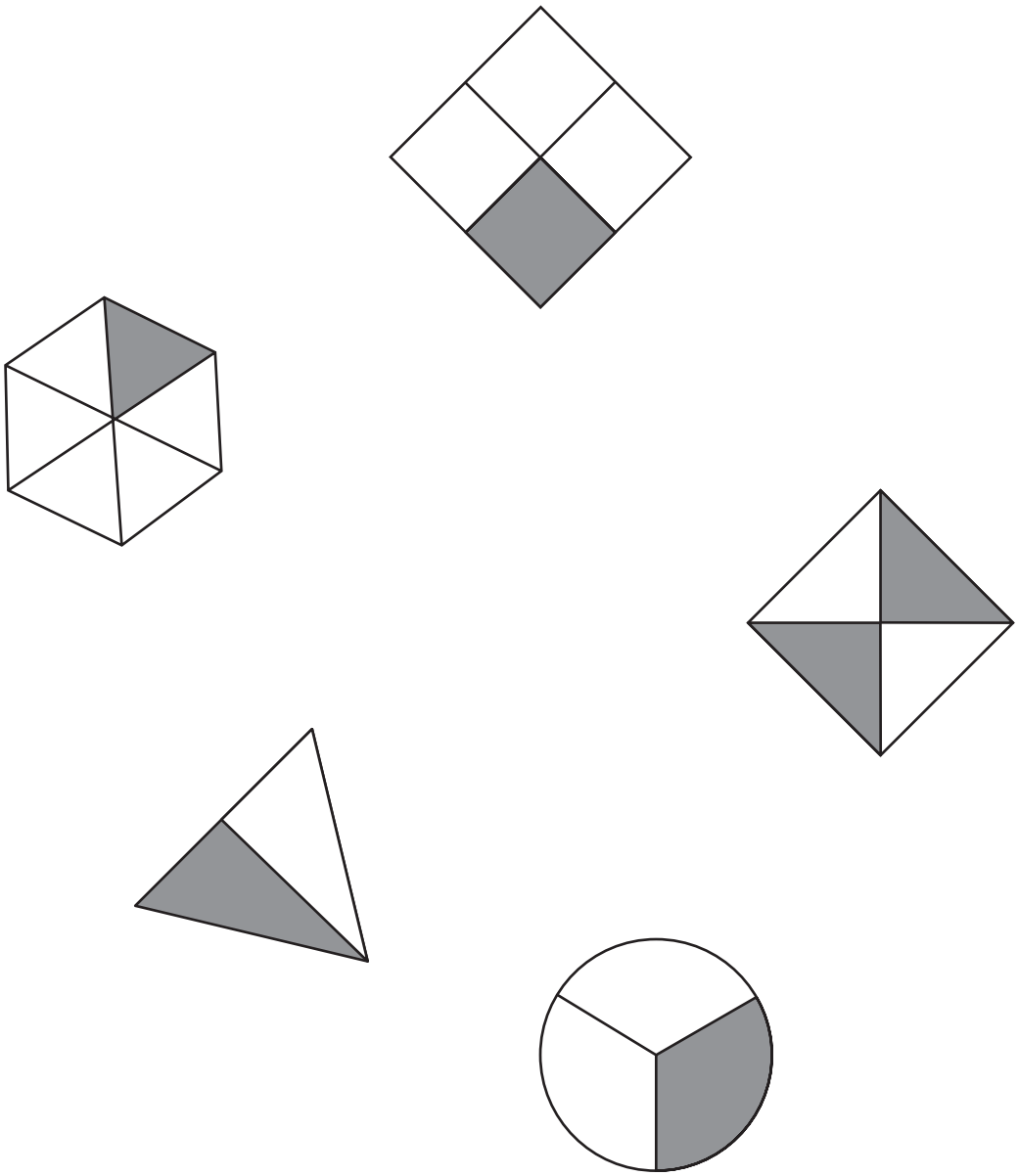

1 mark

Sourced from SATs-Papers.co.uk https://www.SATs-Papers.co.uk

4

$$12 = \square \times 6$$

1 mark

5

96

$\square$

1 mark

6 Match each shape to the correct description.

One is done for you.

shape	description
triangle	has 8 vertices
square	has 3 sides
octagon	has 4 right angles
circle	has no vertices

1 mark

Sourced from SATs-Papers.co.uk https://www.SATs-Papers.co.uk

7 Here are two cards.

+	−

Choose a card to make each calculation correct.

One is done for you.

4 [+] 1 = 5

23 [ ] 1 = 22

40 [ ] 1 = 39

19 [ ] 1 = 20

1 mark

8

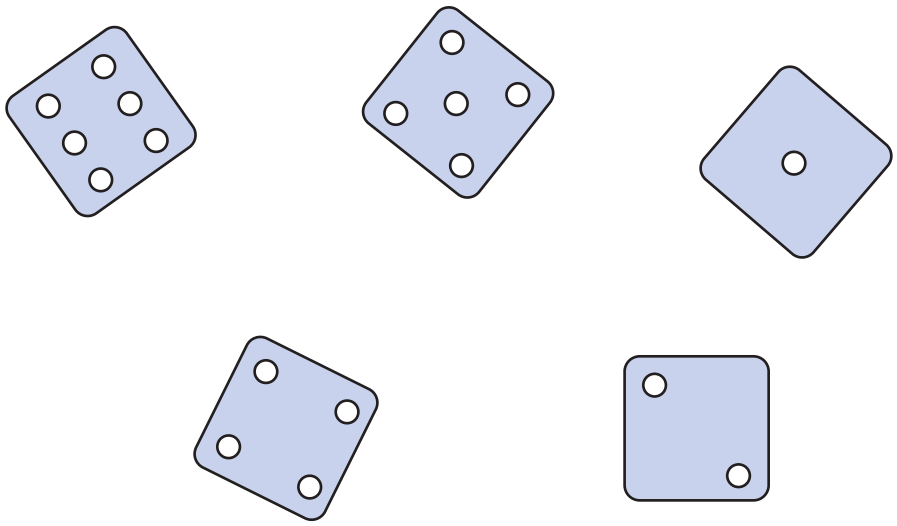

Circle the **three** dice that add up to **13**

1 mark

Sourced from SATs-Papers.co.uk https://www.SATs-Papers.co.uk

9

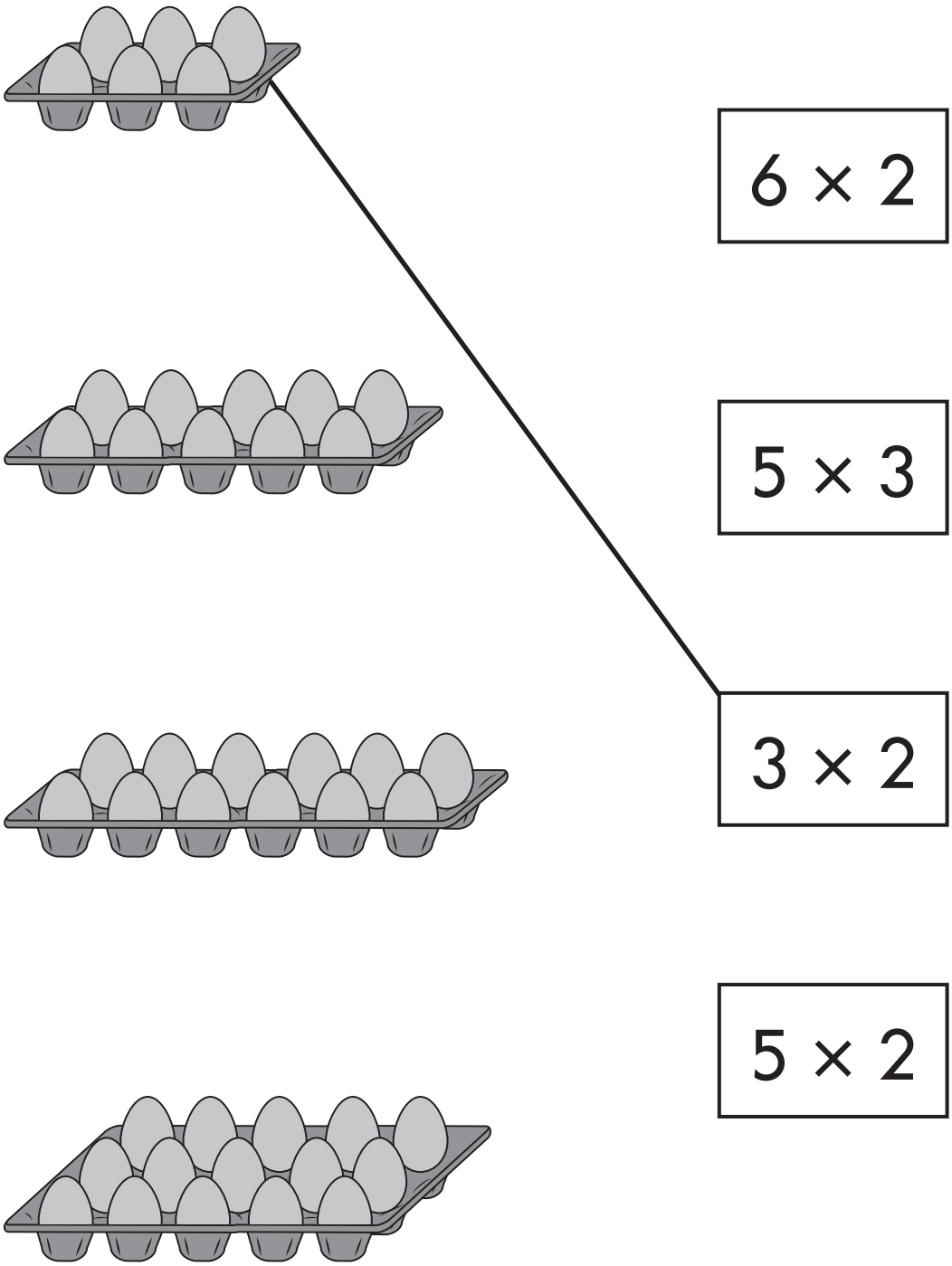

Match each egg box to the correct multiplication.

One is done for you.

1 mark

10

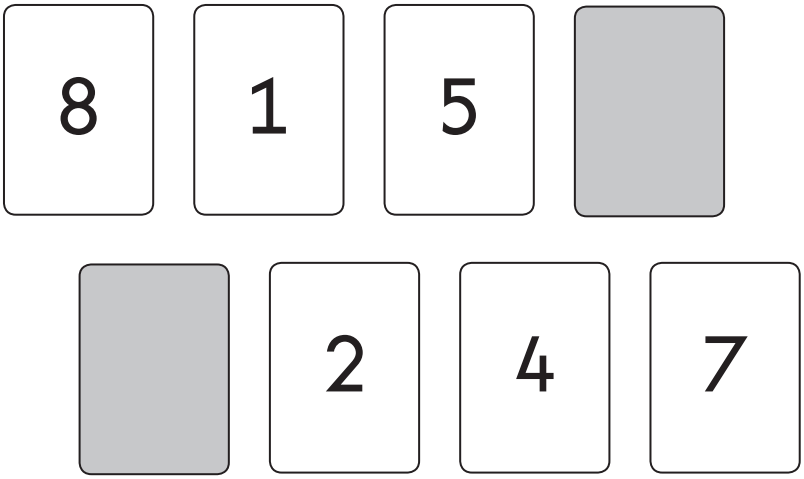

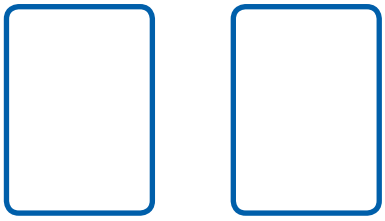

Sam has cards that are numbered 1 to 8

Sam turns over two of the cards.

Which two cards has Sam turned over?

Write the numbers on the cards below.

1 mark

Sourced from SATs-Papers.co.uk https://www.SATs-Papers.co.uk

11 Complete the number sentences.

One is done for you.

$\frac{1}{2}$ of $\boxed{8} = 4$

$\frac{1}{2}$ of $\boxed{} = 3$

1 mark

12 Write the missing numbers in the sequence.

16	14	12			

1 mark

13

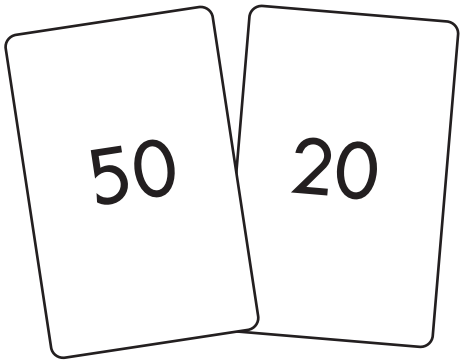

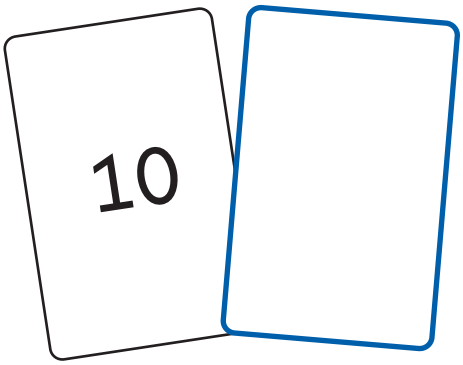

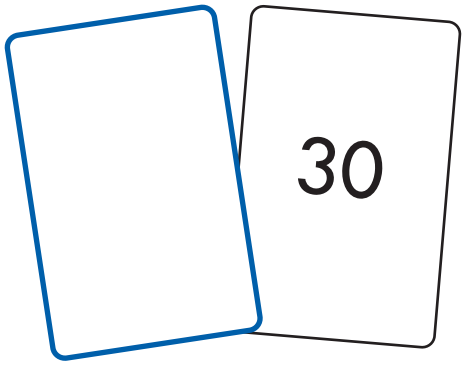

Each pair of cards has a **total of 70**

Write numbers to complete the pairs.

One is done for you.

1 mark

Sourced from SATs-Papers.co.uk https://www.SATs-Papers.co.uk

14

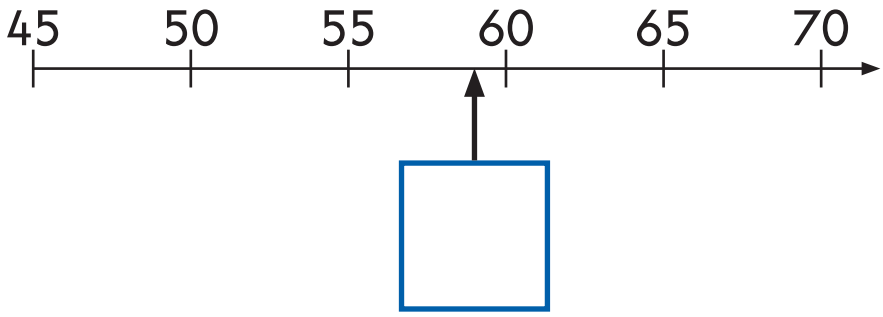

Write the correct number in the box.

1 mark

15

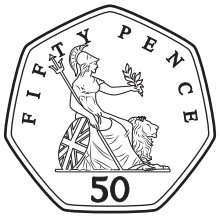

Amy has 50p.

She buys a pencil for **30p**.

Tick the purse that shows how much money Amy has **left**.

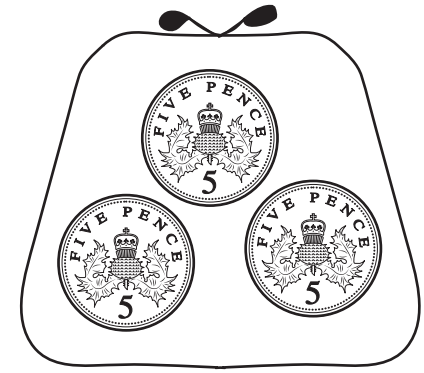

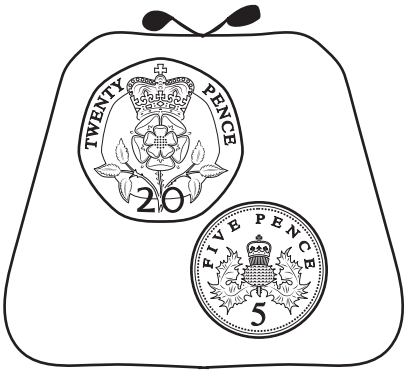

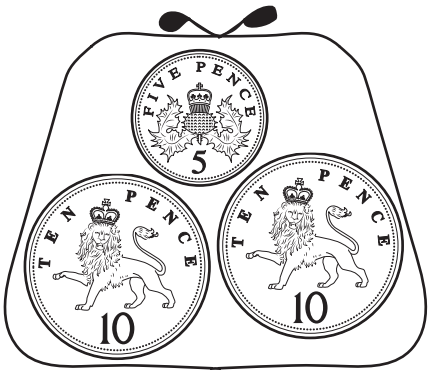

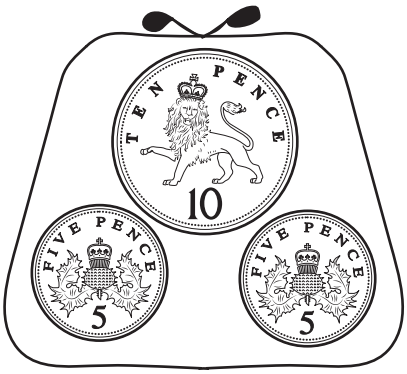

1 mark

Sourced from SATs-Papers.co.uk https://www.SATs-Papers.co.uk

16 Here is a prism.

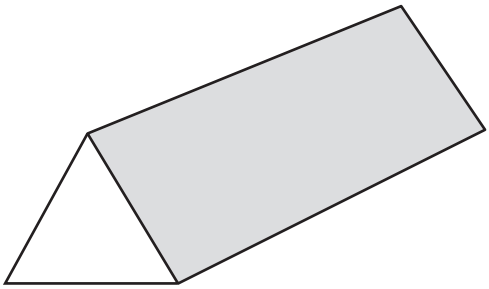

Tick **all** the shapes that are faces on this prism.

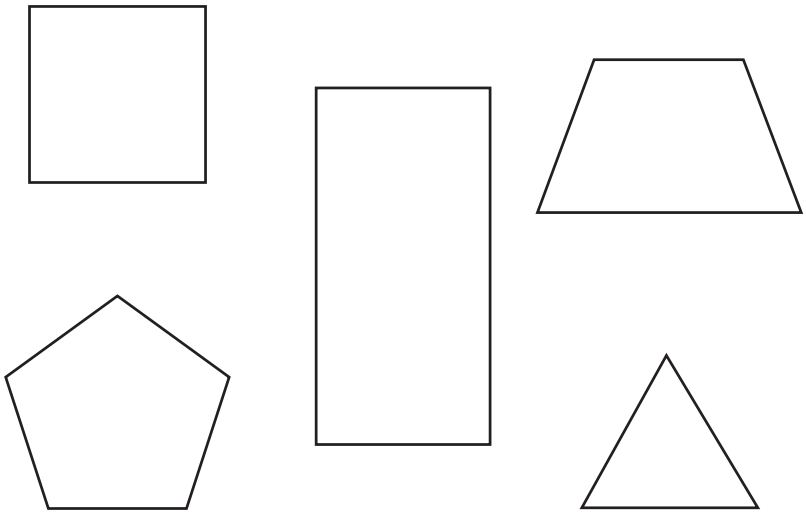

1 mark

17 Match each clock to the time it shows.

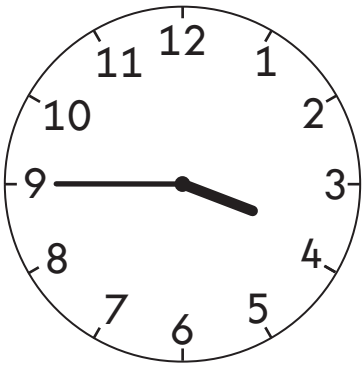

twenty-five past four

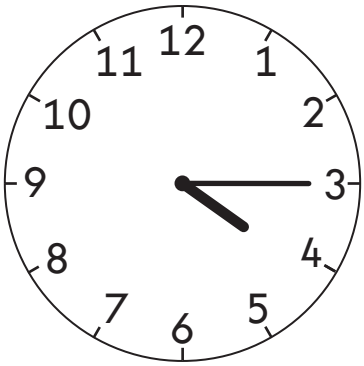

quarter to four

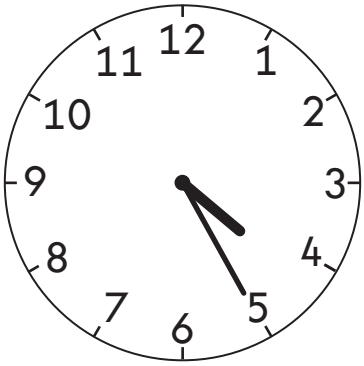

quarter past four

1 mark

Sourced from SATs-Papers.co.uk https://www.SATs-Papers.co.uk

18 Tick the shape that has a line of symmetry.

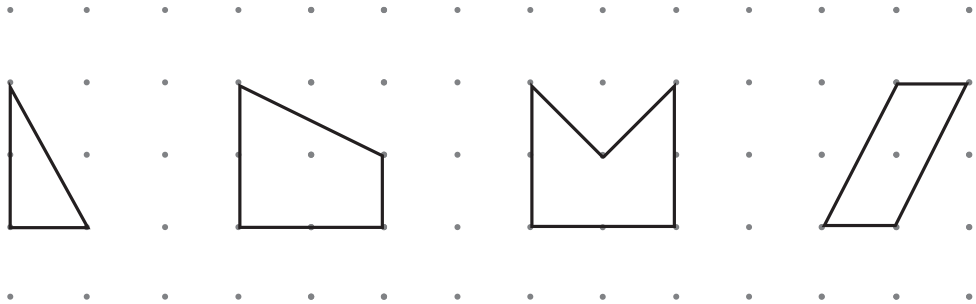

1 mark

19 Write the next number sentence in the pattern.

1 + 2 + 3 = 6

2 + 3 + 4 = 9

3 + 4 + 5 = 12

4 + 5 + 6 = 15

☐ + ☐ + ☐ = ☐

1 mark

20

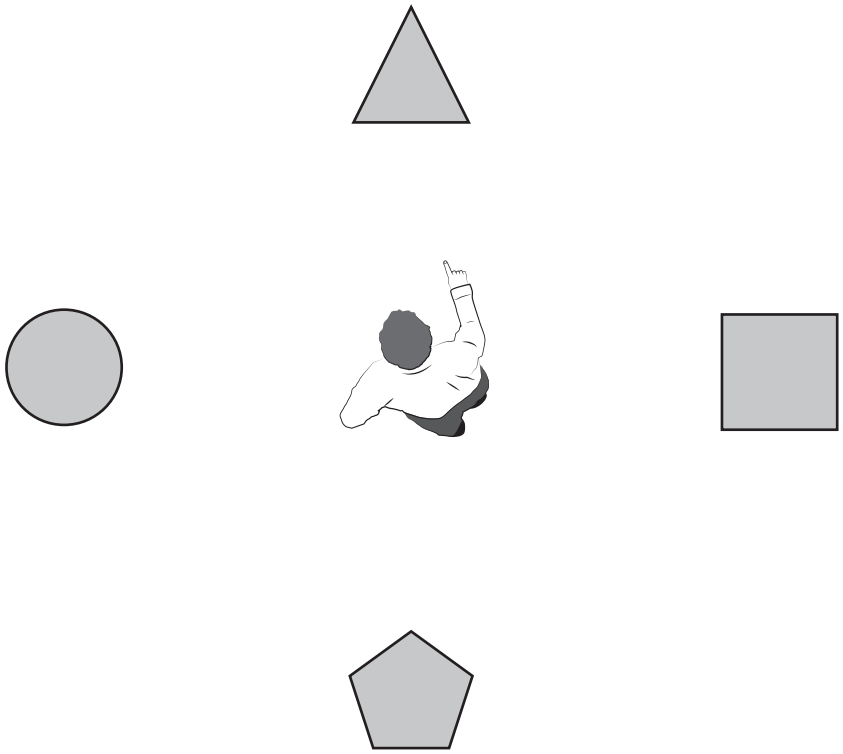

Sam is pointing at the triangle.

He turns a **half turn**.

Tick the shape Sam is pointing at after the half turn.

1 mark

Sourced from SATs-Papers.co.uk https://www.SATs-Papers.co.uk

21 Sam has four number cards.

10	20	30	40

Use **three** of his cards to make these correct.

27 + ☐ = 67

54 − ☐ = 34

☐ + 88 = 98

2 marks

22

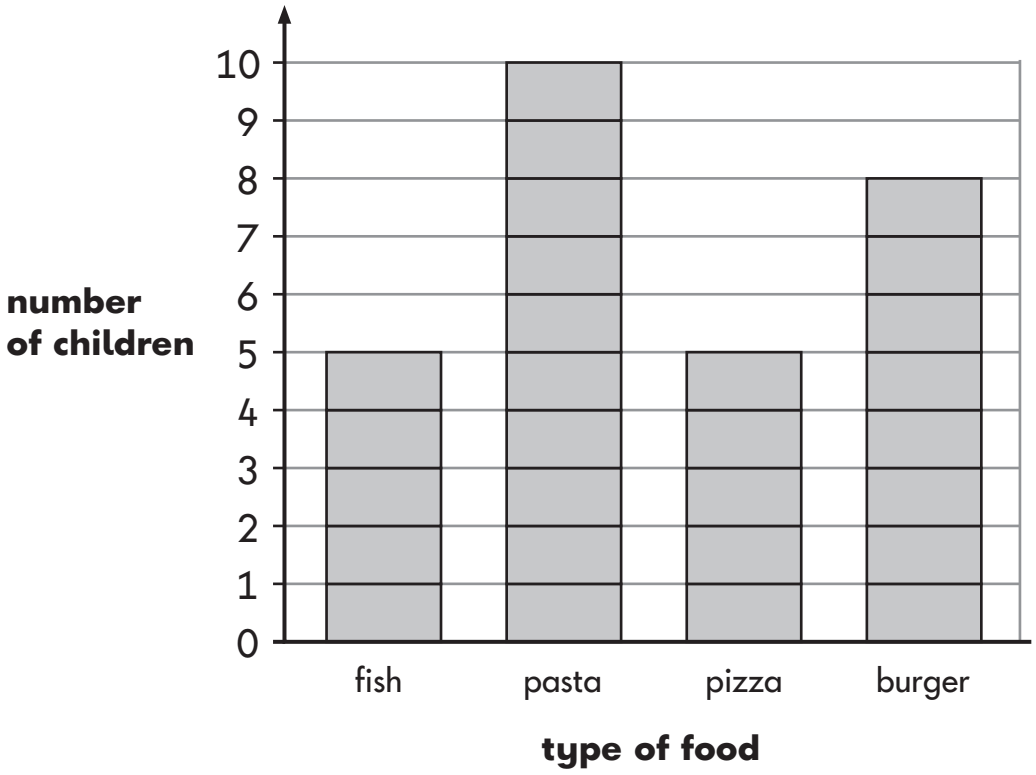

This chart shows what class 2 ate for lunch today.

Fewer children ate pizza than burger.

How many fewer?

children

1 mark

Sourced from SATs-Papers.co.uk
https://www.SATs-Papers.co.uk

23

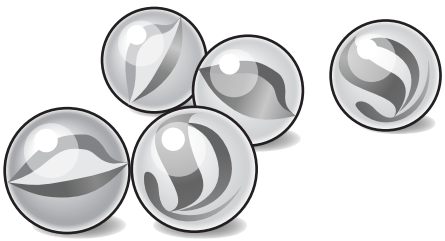

Ben has **five** marbles.

Kemi has **seven times** that number.

How many marbles does Kemi have?

marbles

1 mark

24 Sam plays a maths game.

Each 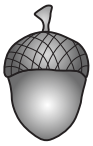 is equal to **2** points.

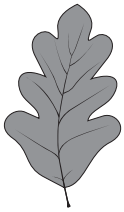 + 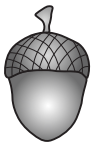 + 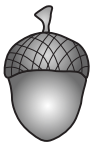 = 10 points

How many points is **one** 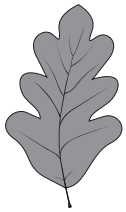 equal to?

points

1 mark

Sourced from SATs-Papers.co.uk https://www.SATs-Papers.co.uk

25 Write five coins that have a total of 37p.

p	p	p	p	p

1 mark

26

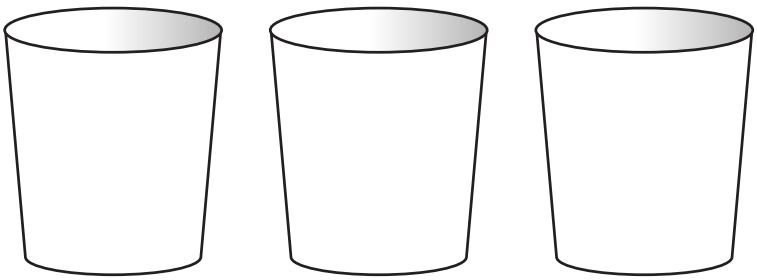

Ajay has **30** pencils.

He shares them equally between **3** pots.

Complete the number sentence to show how Ajay shares the pencils.

$\square \div \square = \square$

1 mark

27 Some children make a chart of how many books they read in a week.

Key: ▢ stands for **1** book

Ben	▢ ▢ ▢ ▢
Kemi	▢ ▢ ▢ ▢ ▢ ▢
Ajay	▢ ▢ ▢ ▢ ▢ ▢ ▢ ▢
Sita	▢ ▢ ▢

Which children read **fewer than 5** books?

Circle them.

Ben **Kemi**

Ajay **Sita**

1 mark

Sourced from SATs-Papers.co.uk https://www.SATs-Papers.co.uk

28 Put a **digit** into each empty box to make the calculation correct.

1		+		3	=	2	9

1 mark

29

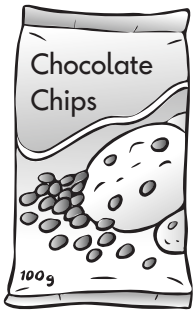

There are **100g** of chocolate chips in the bag.

Sita uses **25g**.

Ben uses **35g**.

How many grams of chocolate chips are **left** in the bag?

Show your working

g

2 marks

Sourced from SATs-Papers.co.uk
https://www.SATs-Papers.co.uk

30

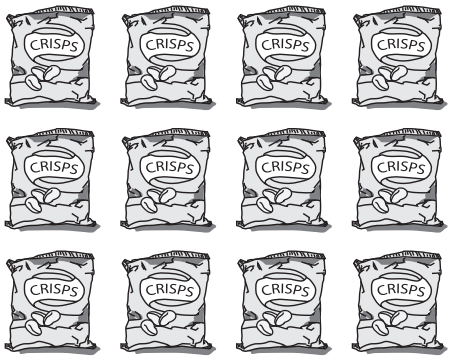

A shop has 12 bags of crisps.

It sells $\frac{1}{4}$ of the bags.

How many bags of crisps did the shop **sell**?

bags

1 mark

31 Ben has **63** beads.

He gives **37** beads away.

How many beads does Ben have **left**?

beads

1 mark

32

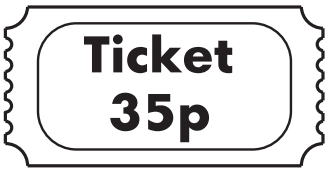

Ben has **90p**.

He buys **2** tickets.

Each ticket costs **35p**.

How much money does Ben have **left**?

Show your working

p

2 marks

End of test

Sourced from SATs-Papers.co.uk
https://www.SATs-Papers.co.uk

[BLANK PAGE]

Please do not write on this page.

Standards & Testing Agency

2019 key stage 1 mathematics
Paper 2: reasoning
Print version product code: STA/19/8208/p ISBN: 978-1-78957-004-5
Electronic PDF version product code: STA/19/8208/e ISBN: 978-1-78957-023-6

For more copies
Additional printed copies of this booklet are not available. It can be downloaded from https://ncatools.education.gov.uk during May 2019, or afterwards from https://www.gov.uk/government/collections/national-curriculum-assessments-practice-materials.

© Crown copyright 2019

Re-use of Crown copyright in test materials
Subject to the exceptions listed below, the test materials on this website are Crown copyright and you may re-use them (not including logos) free of charge in any format or medium in accordance with the terms of the Open Government Licence v3.0 which can be found on the National Archives website and accessed via the following link: www.nationalarchives.gov.uk/doc/open-government-licence. When you use this information under the Open Government Licence v3.0, you should include the following attribution: 'Contains material developed by the Standards and Testing Agency for 2019 national curriculum assessments and licensed under Open Government Licence v3.0' and where possible provide a link to the licence.

OGL

Exceptions – third-party copyright content in test materials
You must obtain permission from the relevant copyright owners, as listed in the '2019 key stage 1 tests copyright report', for re-use of any third-party copyright content which we have identified in the test materials, as listed below. Alternatively, you should remove the unlicensed third-party copyright content and/or replace it with appropriately licensed material.

Third-party content
These materials contain no third-party copyright content.

If you have any queries regarding these test materials, contact the national curriculum assessments helpline on 0300 303 3013 or email assessments@education.gov.uk.

Sourced from SATs-Papers.co.uk https://www.SATs-Papers.co.uk