Can I compare angles? (Y3)

Reasoning and problem solving

This page does not need to be printed. Write the short date and the above question in your maths book, underlining them neatly with a ruler.

1)

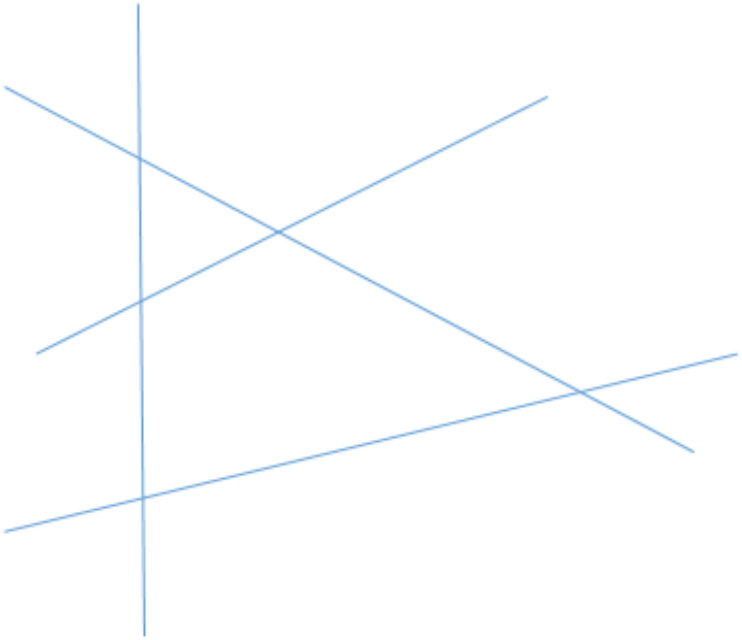

Label the acute angles (A) and obtuse angles (O) on the diagram below

2)

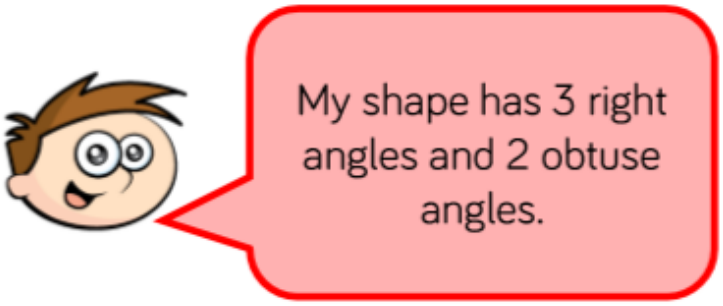

Teddy describes a shape.

What could Jack's shape look like?

Describe a shape in terms of it's angles for a friend to draw.

Answers are on the next page.

Compare Angles

Reasoning and Problem Solving

Label the acute angles (A) and obtuse angles (O) on the diagram below

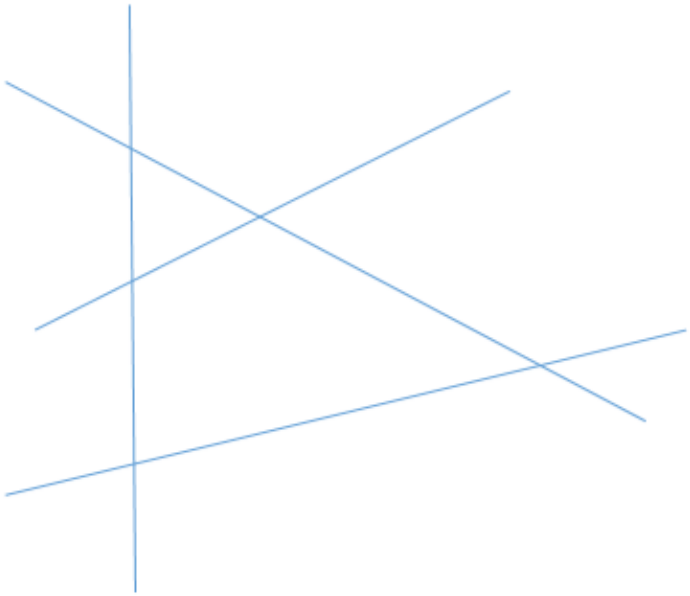

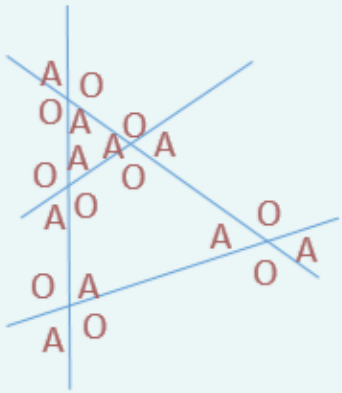

Teddy describes a shape.

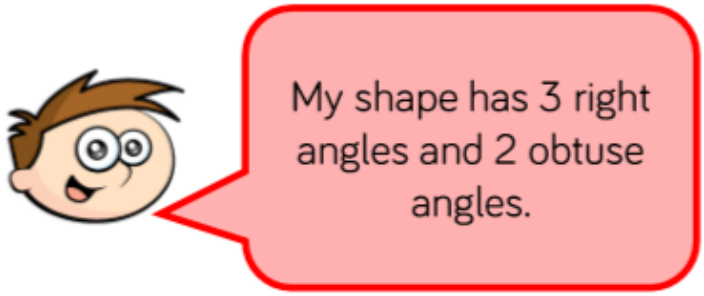

What could Jack's shape look like?

Describe a shape in terms of it's angles for a friend to draw.

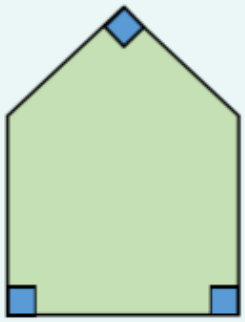

Possible answer: